1 ☐ = 8,463 + 1000

1 mark

2 ☐ + 1000 = 6,394

1 mark

3 ☐ + 10 = 537

1 mark

4 ☐ = 9,000 + 100

1 mark

5 ☐ - 100 = 1,267

1 mark

6 ☐ - 10 = 391

1 mark

7 What number is 100 **less** than 273

1 mark

8 What number is 1,000 **less** than 7,184

1 mark

9 What number is 1,000 **more** than 29,631

1 mark

10 Complete this table with the missing numbers.

One row has been done for you.

Number	10 more
530	540
98	
	61
	854

2 marks

11 Complete this table with the missing numbers.

One row has been done for you.

Number	1,000 more
2,500	3,500
25	
	7,057
	12,850

2 marks

12

Order these numbers starting with the **largest.**
Match each number with its order.

653	1st	largest
861	2nd	
892	3rd	
679	4th	smallest

1 mark

13

Order these numbers starting with the **largest.**
Match each number with its order.

103,500	1st	largest
103,050	2nd	
100,530	3rd	
105,300	4th	smallest

1 mark

14

Three numbers are shown below.

Circle the largest number

7,829 7,952 7,925

1 mark

15

>	<

Write the correct symbol in each box to make the statements correct.

2,537		2,618
982		948
3,500		3,060

2 marks

16

Order these numbers starting with the **largest.**
Match each number with its order.

8,601,570	1st	largest
8,501,705	2nd	
8,610,094	3rd	
8,501,472	4th	smallest

1 mark

17

Three numbers are shown below.

Circle the largest number

684,381 683,986 684,379

1 mark

18 Write nine hundred and forty five as a **number**.

1 mark

19 Write the number 376 in **words**.

1 mark

20 Write six thousand and eighty one as a **number**.

1 mark

21 Write the number 700,197 in **words**.

1 mark

22 Write three million as a **number**.

1 mark

23 Write the number 510,307 in **words**.

1 mark