Odd and even numbers up to 20

Maths worksheets from urbrainy.com

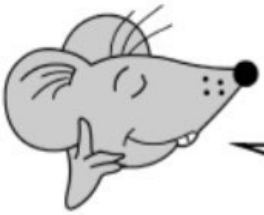

Even numbers come in pairs.

Say whether you think the buttons in each set are an odd or even number.

1.

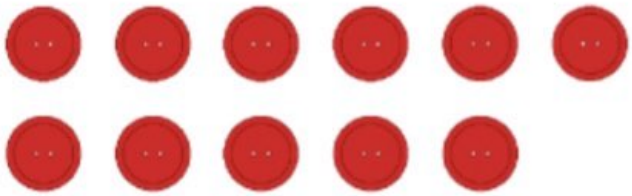

11 is .....

2.

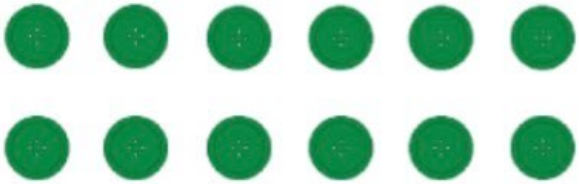

12 is .....

3.

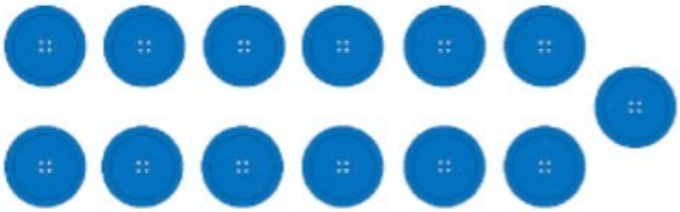

13 is .....

4.

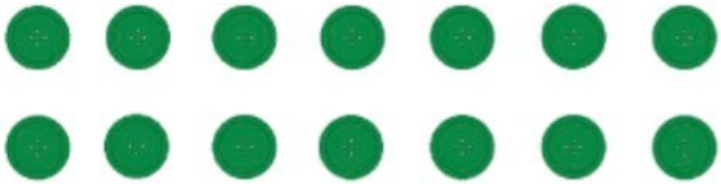

14 is .....

5.

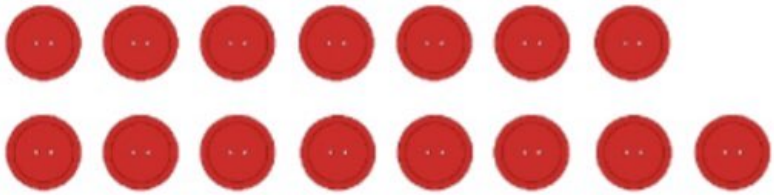

15 is .....

Odd and even numbers up to 20

Maths worksheets from urbrainy.com

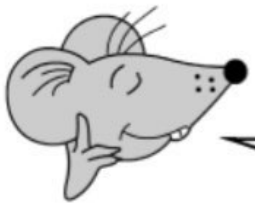

Even numbers come in pairs.

Say whether you think the buttons in each set are an odd or even number.

1.

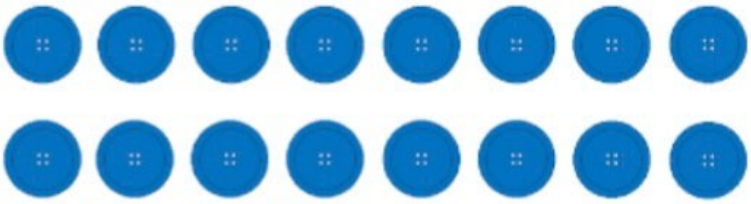

16 is .....

2.

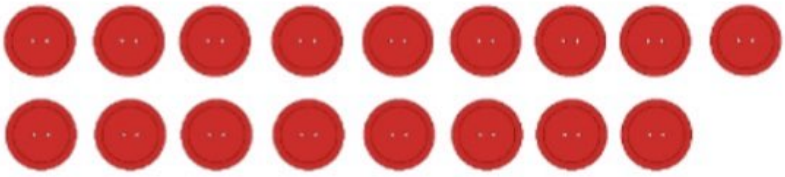

17 is .....

3.

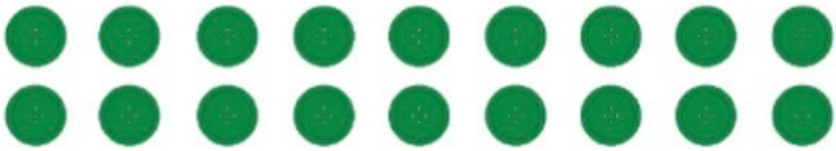

18 is .....

4.

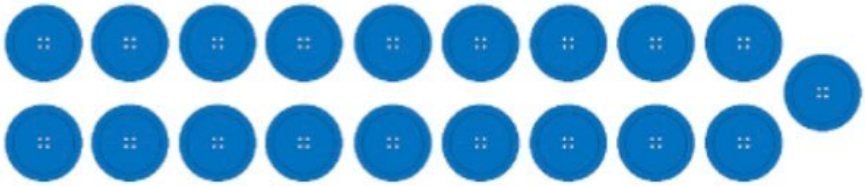

19 is .....

5.

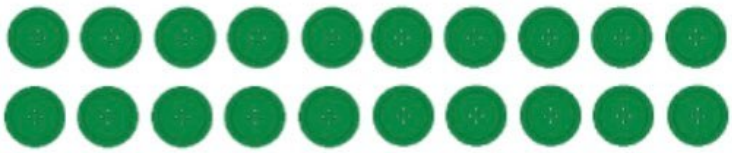

20 is .....

Name:

© URBrainy.com

Odd and even numbers up to 20

Maths worksheets from urbrainy.com

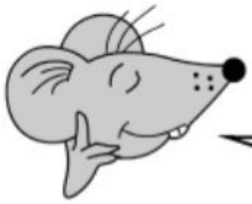

Even numbers come in pairs.

Say whether you think the buttons in each set are an odd or even number.

1.

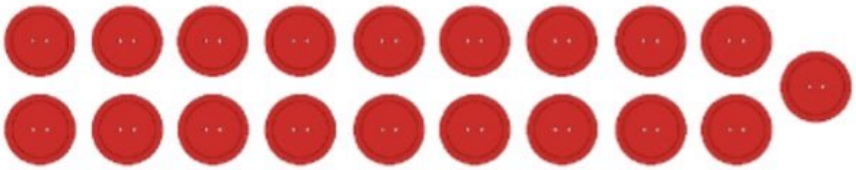

19 is .....

2.

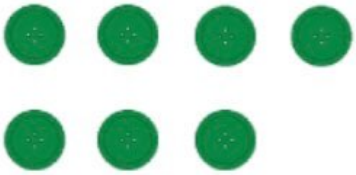

7 is .....

3.

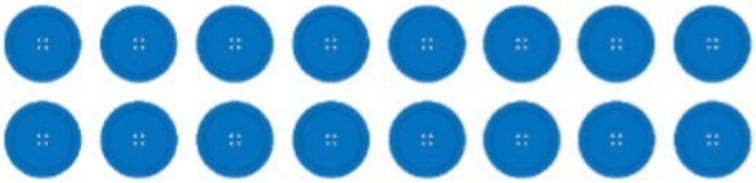

16 is .....

4.

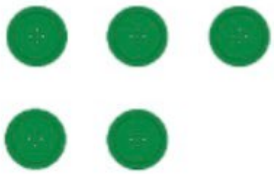

5 is .....

5.

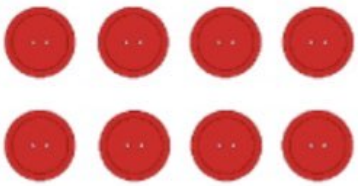

8 is .....

Name:

© URBrainy.com